How Many Apples
Worksheet a

Name _____

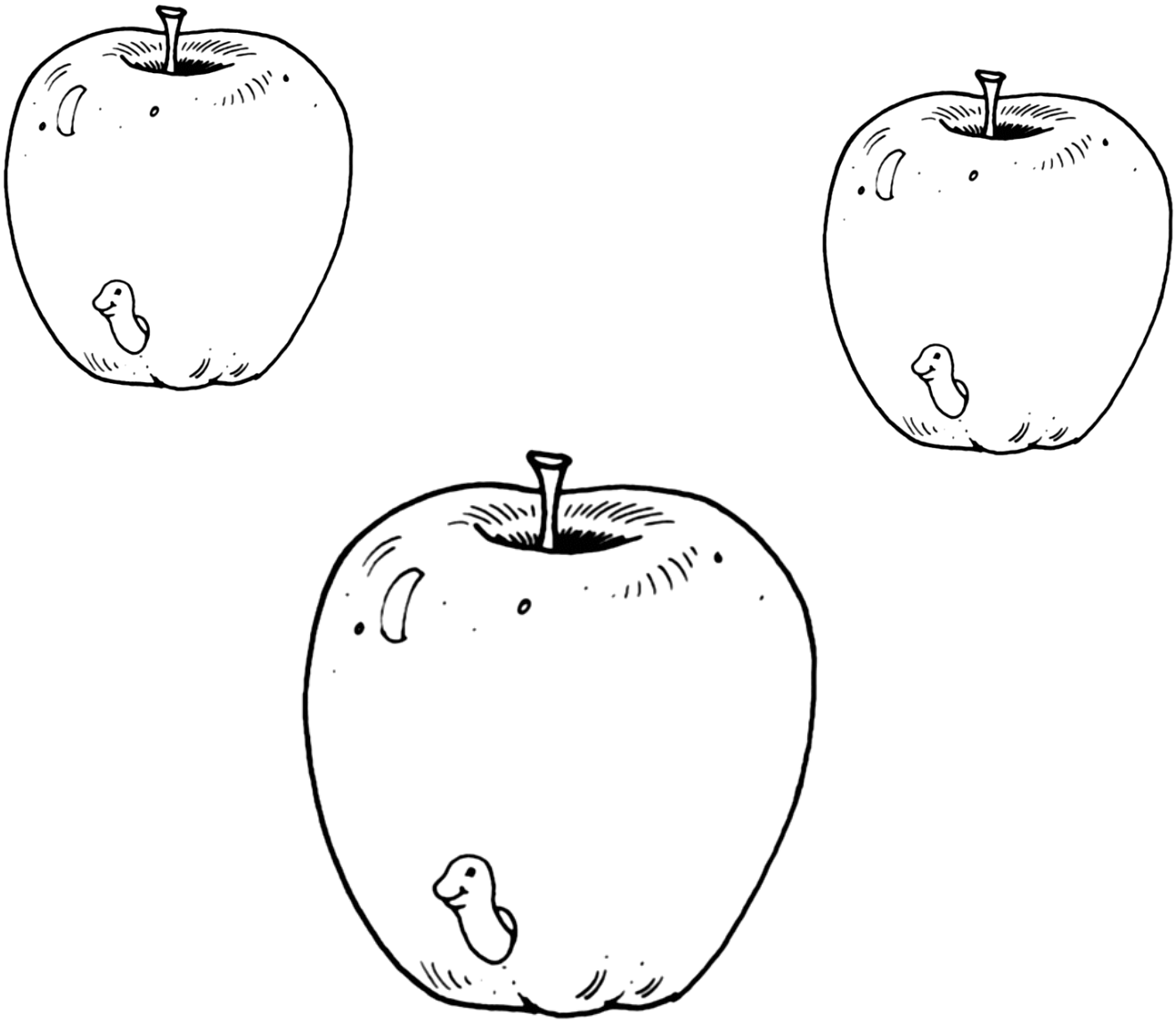

Circle the number that tells how many apples there are.

2	3	5

Color the biggest apple.

Copyright ©2010 T. Smith Publishing. All rights reserved.

Graphics ©2010 JupiterImages Corp.

How Many Apples
Worksheet b

Name _____

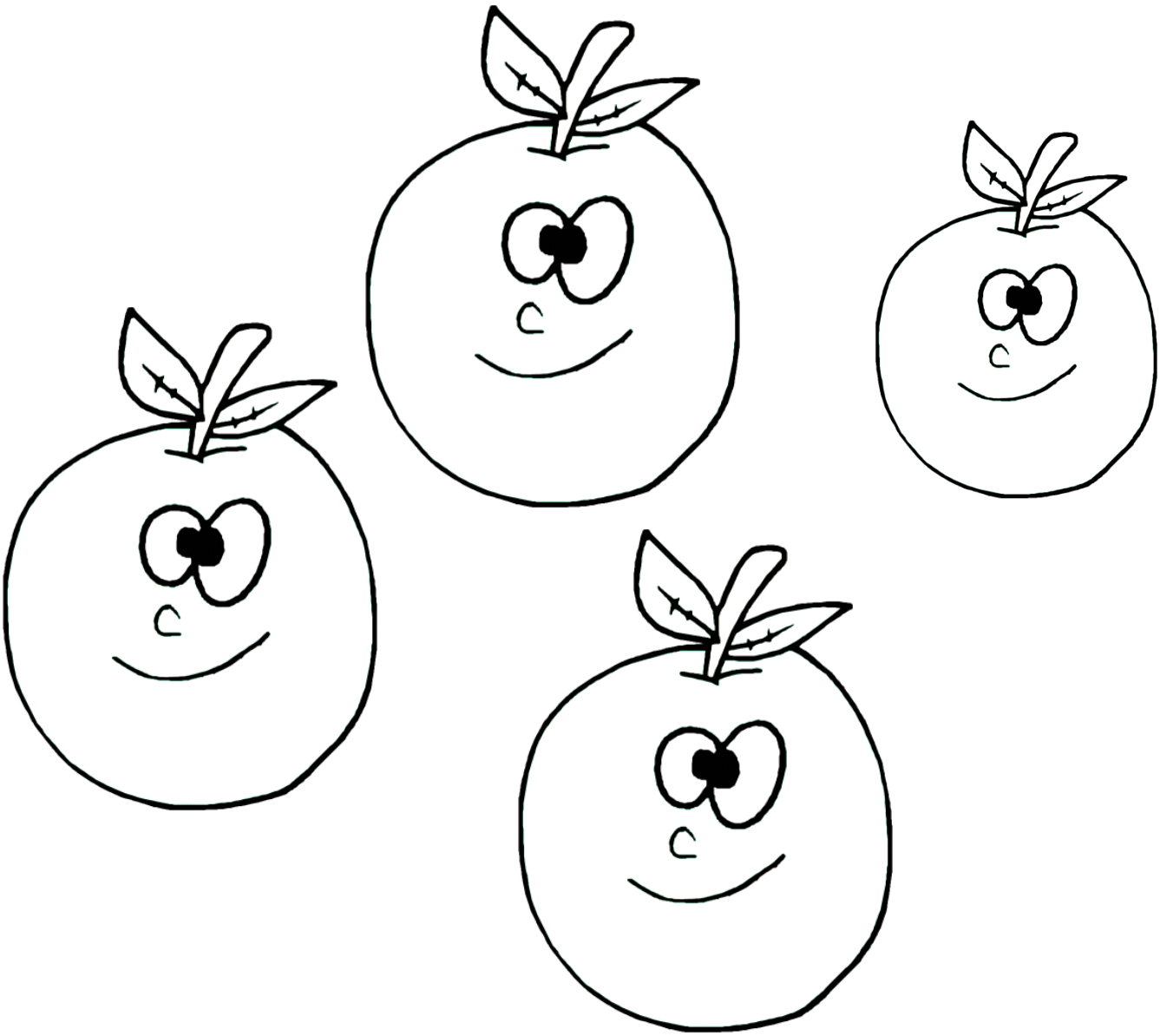

Circle the number that tells how many apples there are.

4 5 6

Color the smallest apple.

Copyright ©2010 T. Smith Publishing. All rights reserved.

www.tlsbooks.com

Graphics ©2010 JupiterImages Corp.

How Many Apples
Worksheet c

Name _____

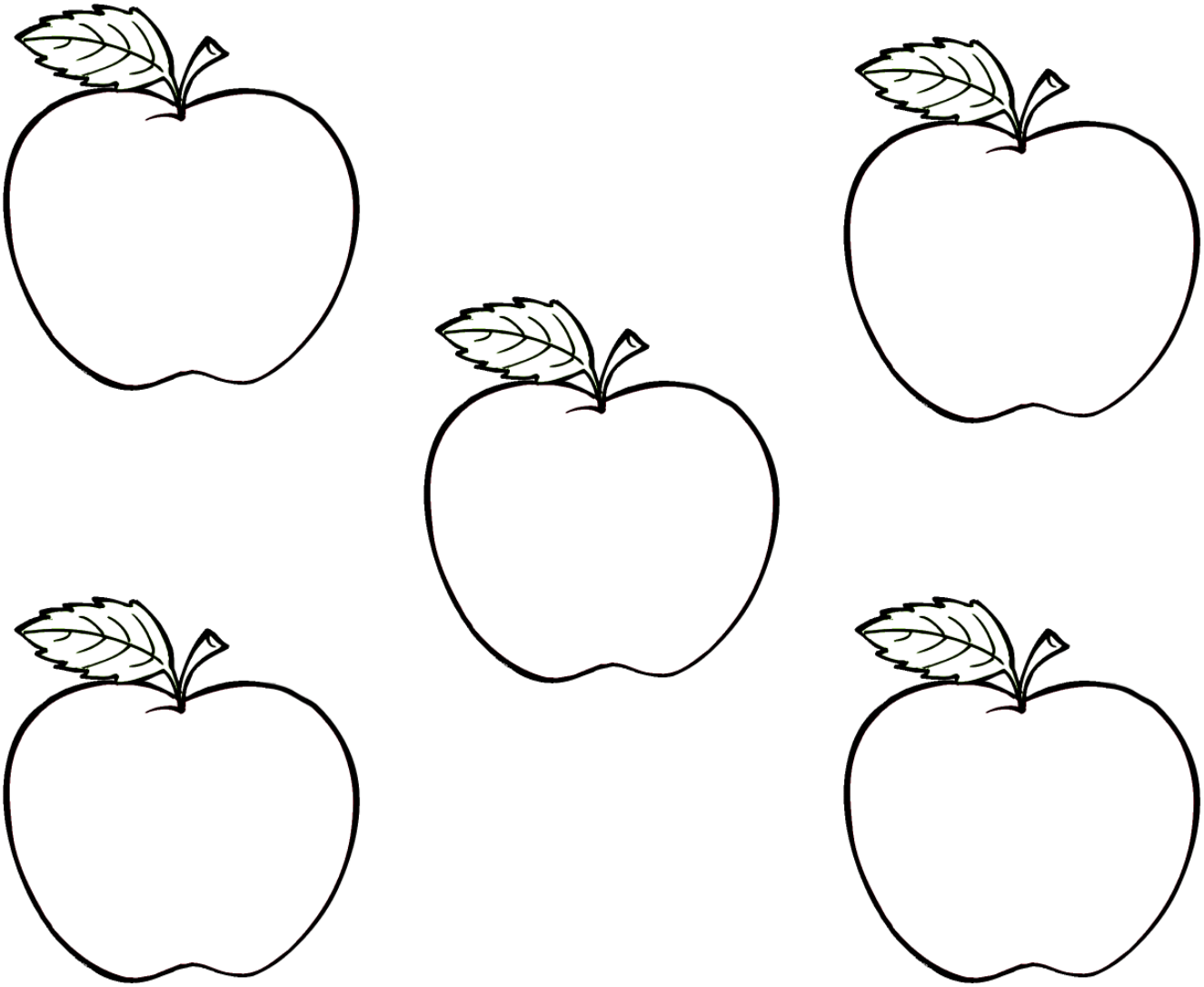

Circle the number that tells how many apples there are.

3 5 6

Color the apple in the middle.

Copyright ©2010 T. Smith Publishing. All rights reserved.

Graphics ©2010 JupiterImages Corp.

How Many Apples
Worksheet d

Name _____

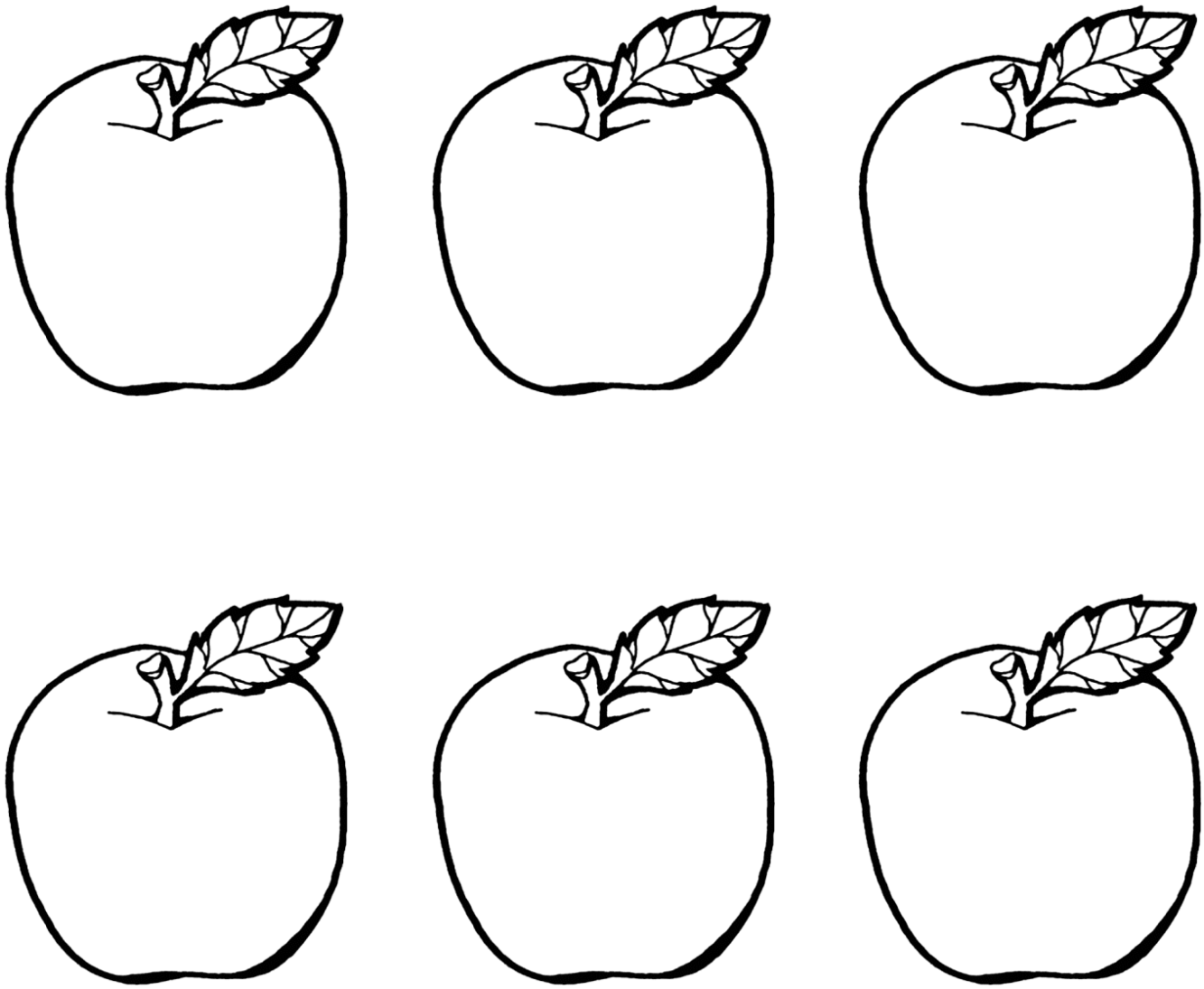

Circle the number that tells how many apples there are.

6 8 9

Color the apples.

Copyright ©2010 T. Smith Publishing. All rights reserved.

www.tlsbooks.com

Graphics ©2010 JupiterImages Corp.

How Many Apples
Worksheets a-d answer key

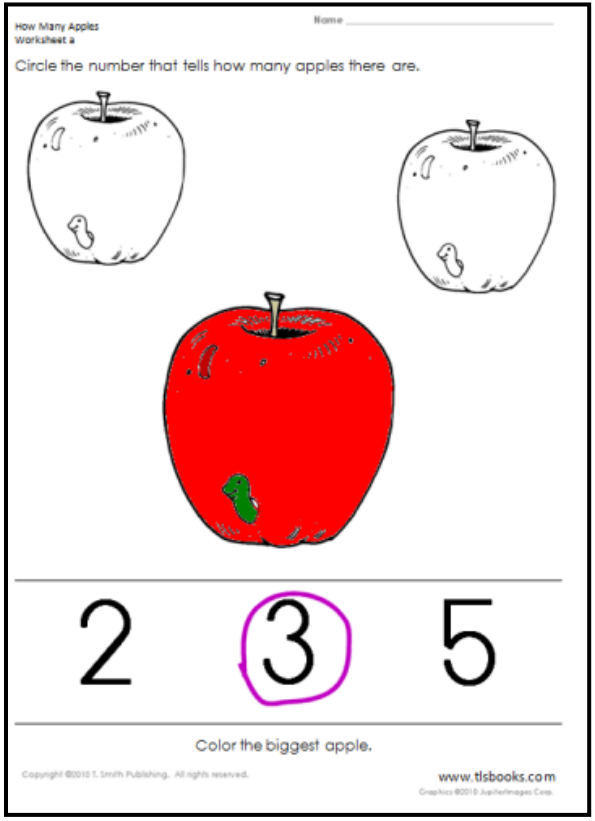

How Many Apples worksheet a

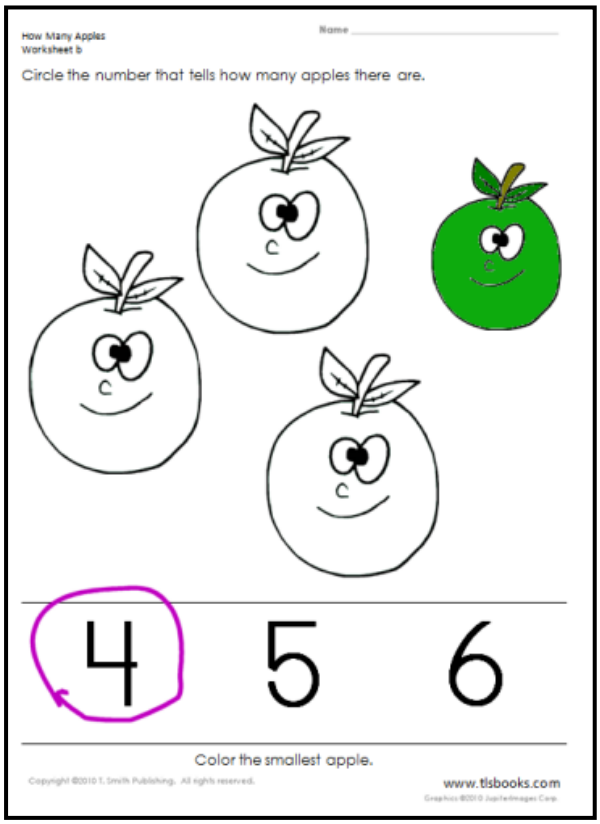

How Many Apples worksheet b

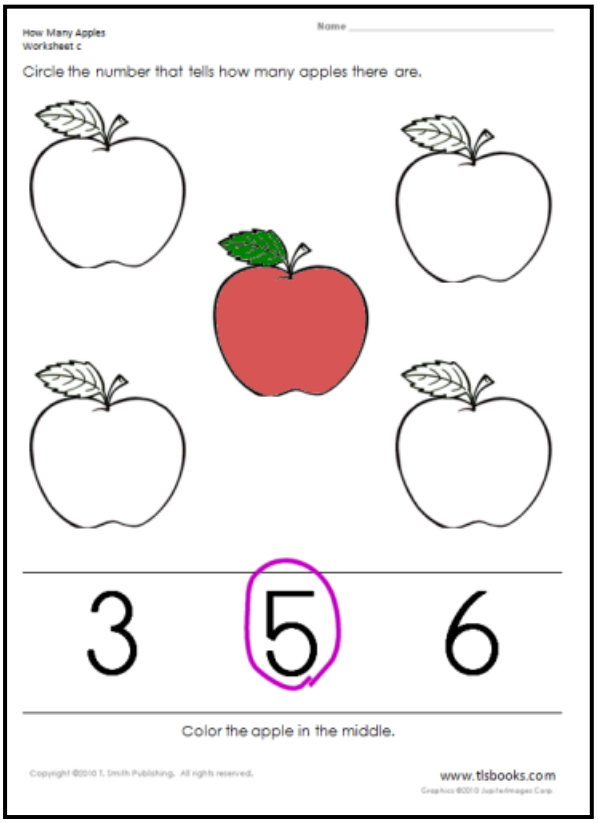

How Many Apples worksheet c

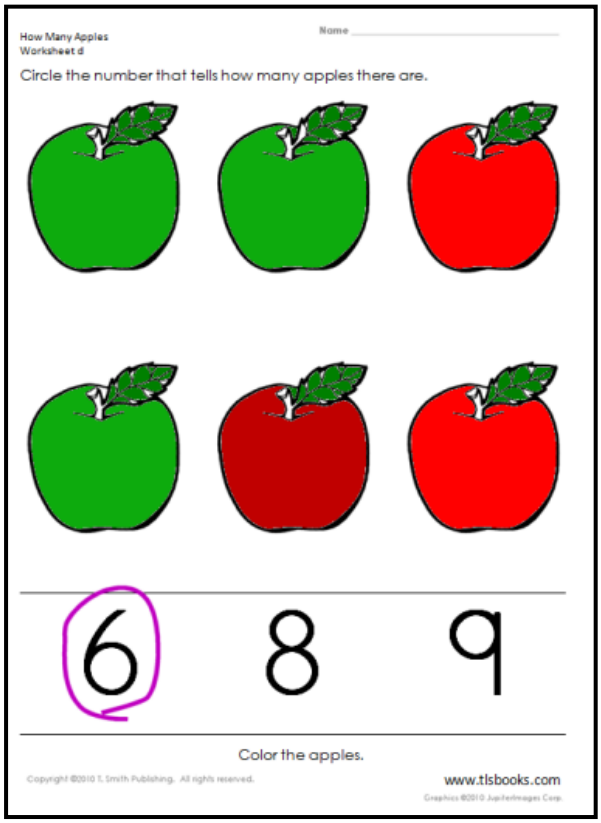

How Many Apples worksheet d

Copyright ©2010 T. Smith Publishing. All rights reserved.

www.tlsbooks.com

Graphics ©2010 JupiterImages Corp.